Making Ten!

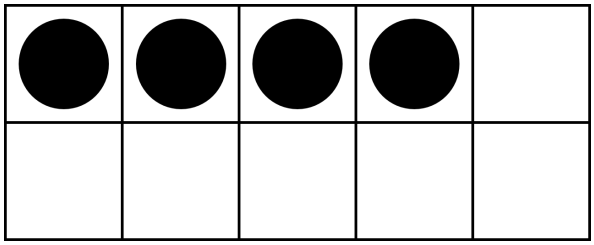

_____ + _____ = 10

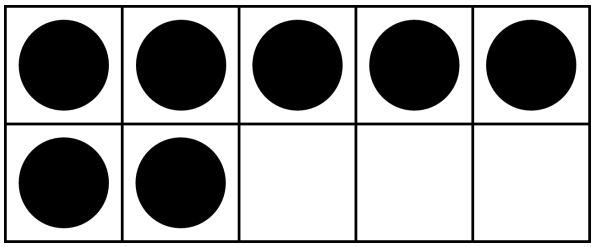

_____ + _____ = 10

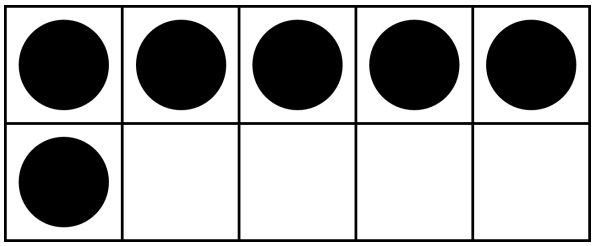

_____ + _____ = 10

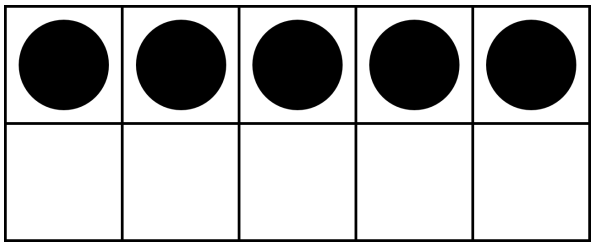

_____ + _____ = 10

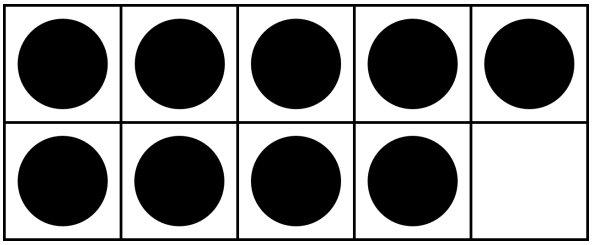

_____ + _____ = 10

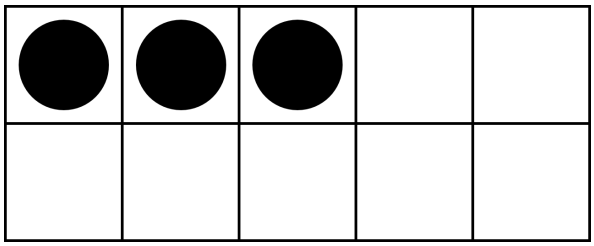

_____ + _____ = 10